Chemistry 3371, Quiz 2

January 28, 2005

Name _____ Recitation _____

1)

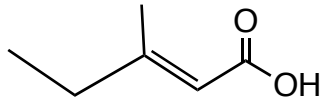

(3 points) Write the IUPAC name for the following compound.

2) (12 points) Give starting material, reagents, or product in the boxes for the following reactions after workup.

a.

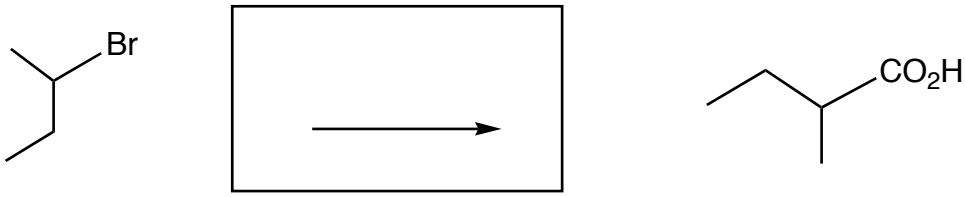

b.

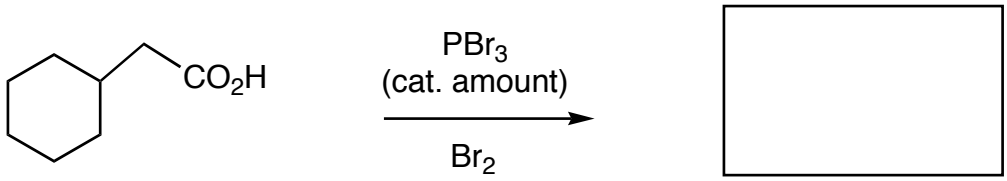

c.

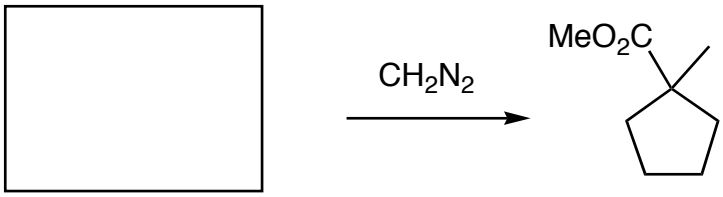

d.

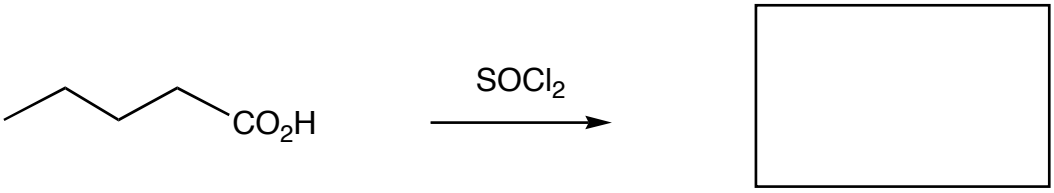

3)

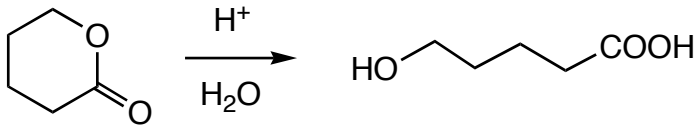

(5 points) Give a mechanism for the following conversion with acid catalysis.